nombre

curso fecha

Pauta Identificar ángulos B

Observe y escriba el nombre del ángulo que representa

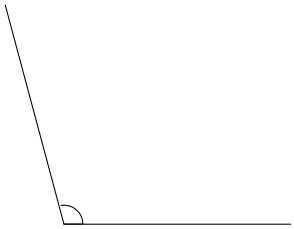

obtuso

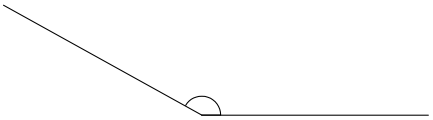

obtuso

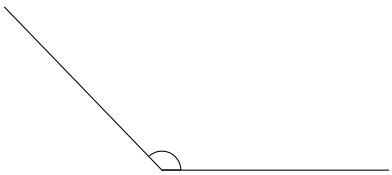

obtuso

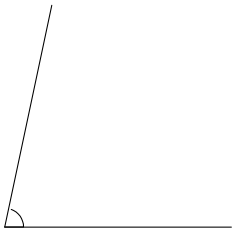

agudo

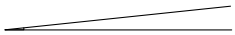

agudo

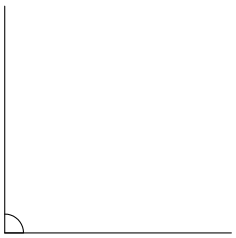

recto

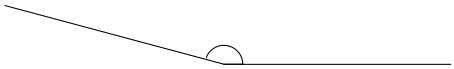

obtuso

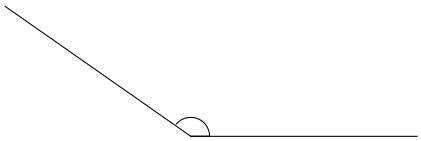

obtuso

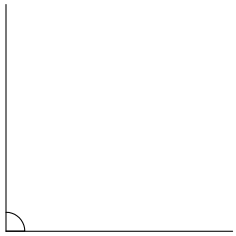

recto

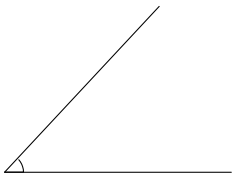

agudo

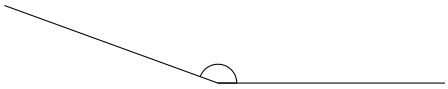

obtuso

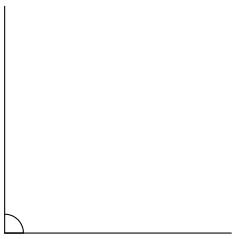

recto