nombre

curso fecha

ACTIVIDADES: SUMANDO O RESTANDO CERO

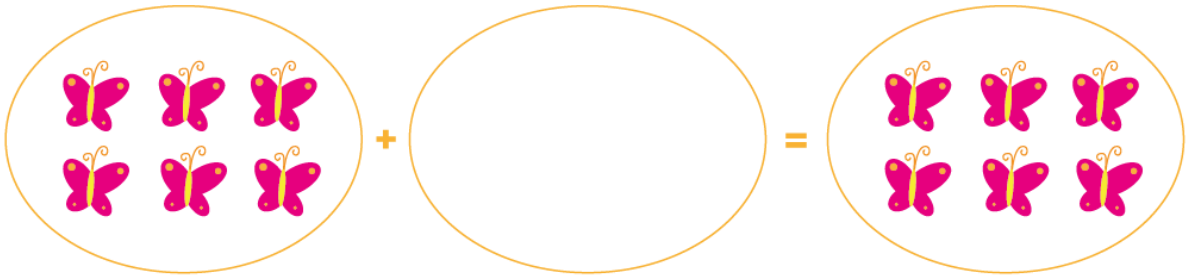

A este grupo de mariposas le sumamos 0 mariposas, nos queda la misma cantidad de mariposas:

1. Completa para que se cumpla la igualdad

a.

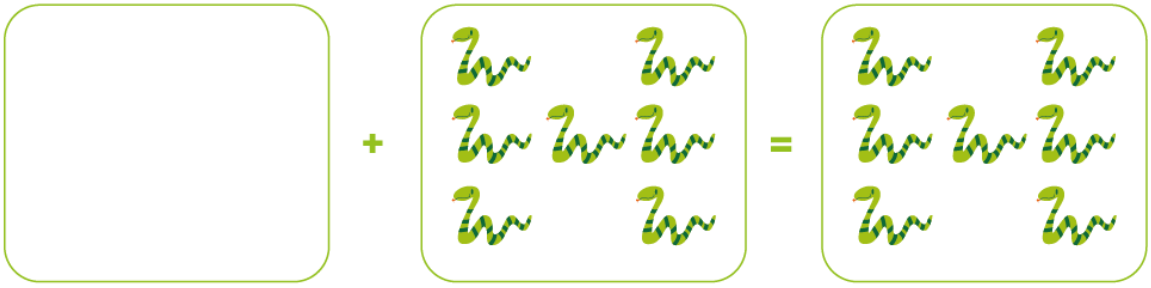

¿Cuántas serpientes sumaste en el primer recuadro? .....

b.

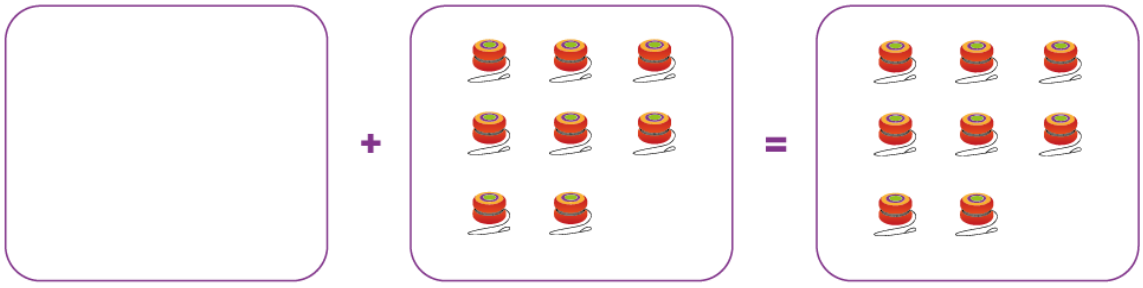

¿Cuántos yoyós agregaste en el primer recuadro para tener 8 yoyós? .....

2. Completa los recuadros:

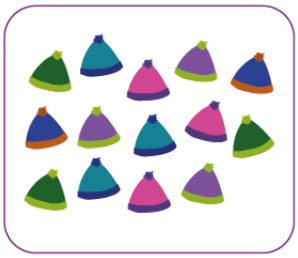

– 0 =

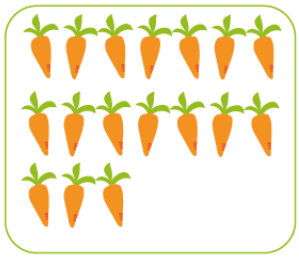

+ 0 =

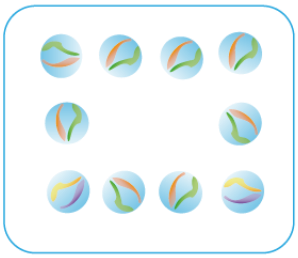

0 +

=

0 – 0 =

3. Completa los recuadros:

5 + 0 =	
0 + 0 =	
1 - 0 =	

13 - 0 =	
0 + 17 =	
0 + 20 =	

14 + 0 =	
0 + 19 =	
18 – 0 =	

Elaborado por: Fabiola Sotelo A.